Name:_____

Halloween Addition!

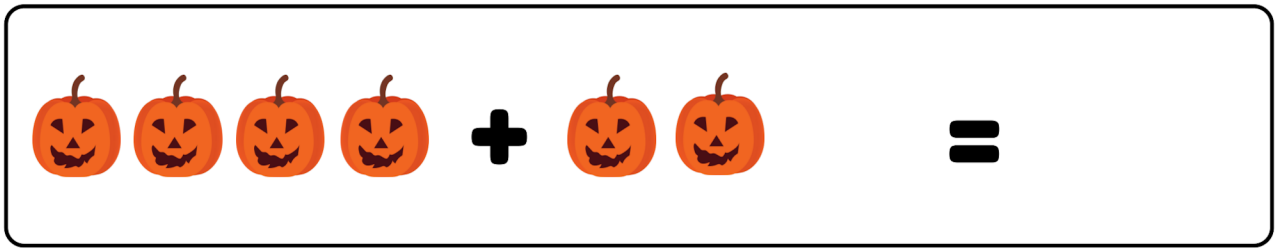

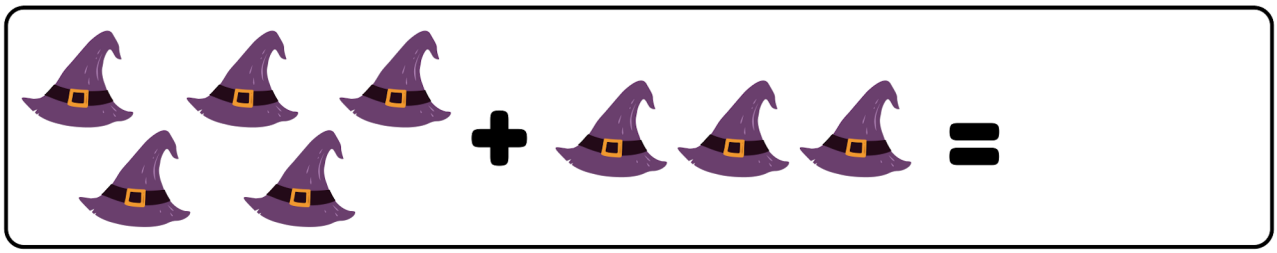

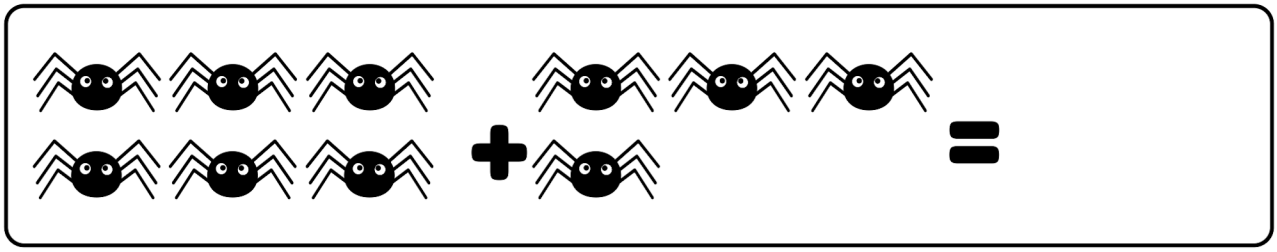

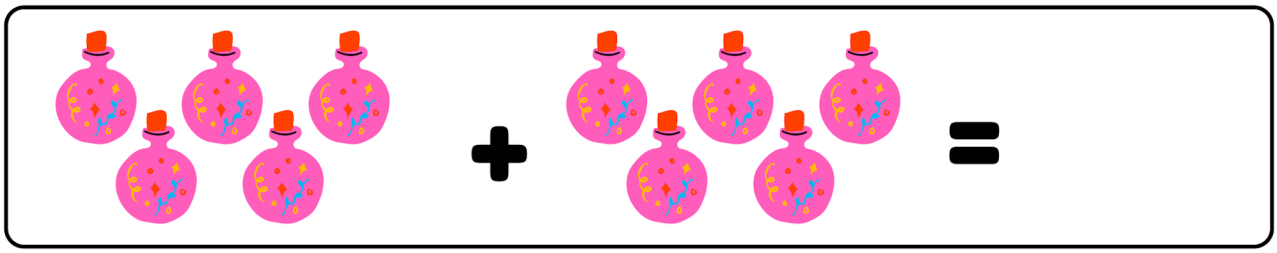

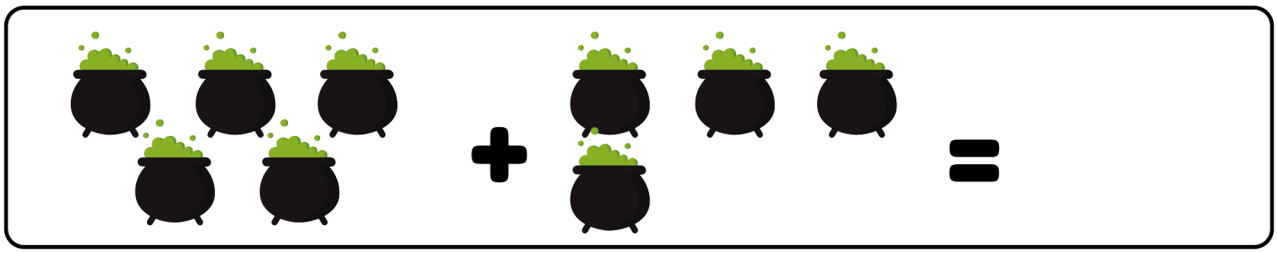

Find the sum in each equation. Write your answer after the equal sign.

Name:_____

Halloween Subtraction!

Find the difference in each equation. Write your answer after the equal sign.

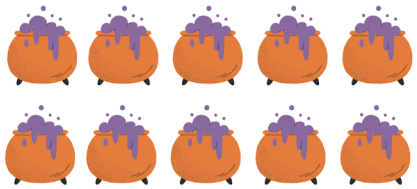 - 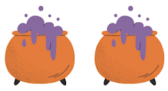 =

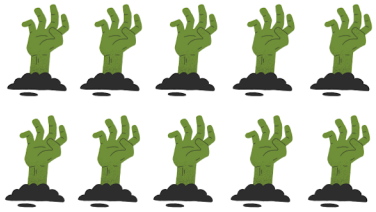 - 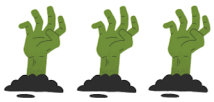 =

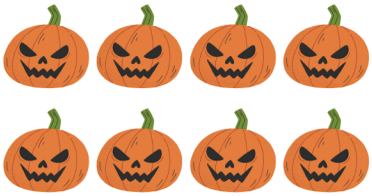 - 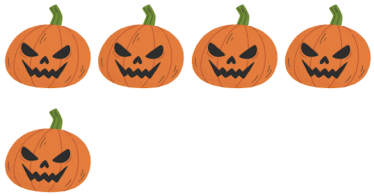 =

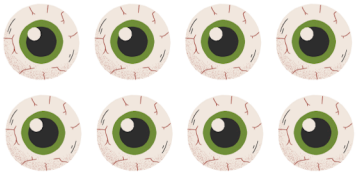 - 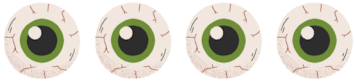 =

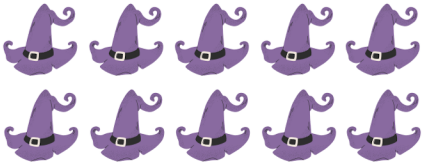 - 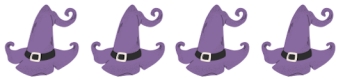 =